Brain International School

Recognised Senior Secondary School, Affiliated to CBSE

Vikas Puri, New Delhi

MATHS REVISION SHEET

TERM – II

GRADE – NURSERY

NAME - _____ DATE-_____

Q1. Write sequential counting 11-30

T	O

T	O

Q2.

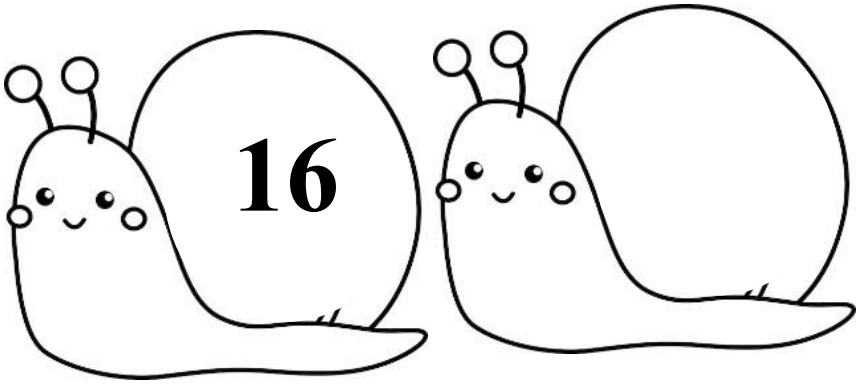

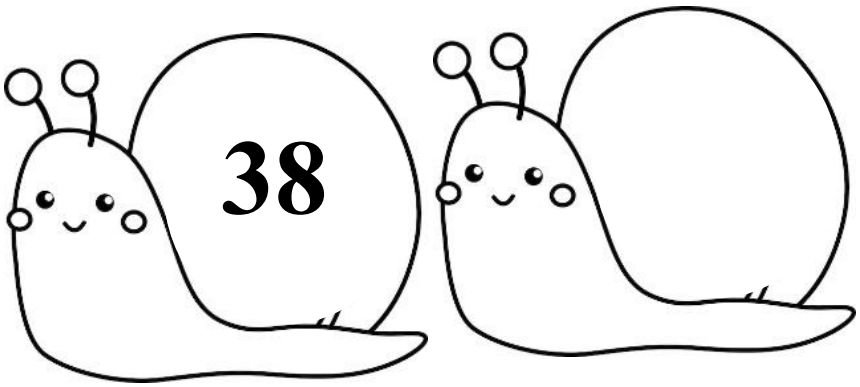

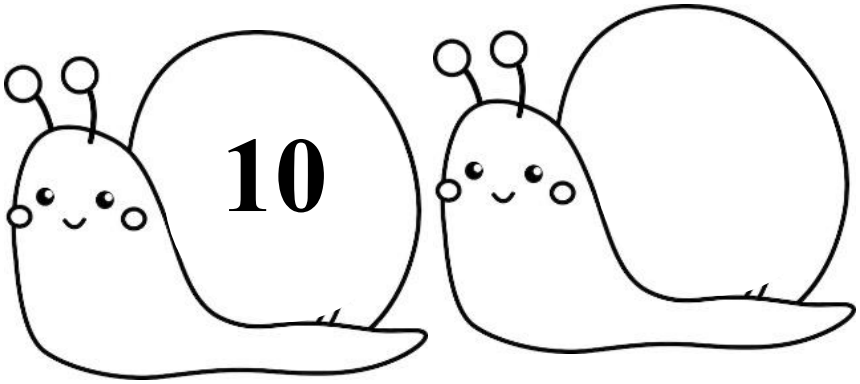

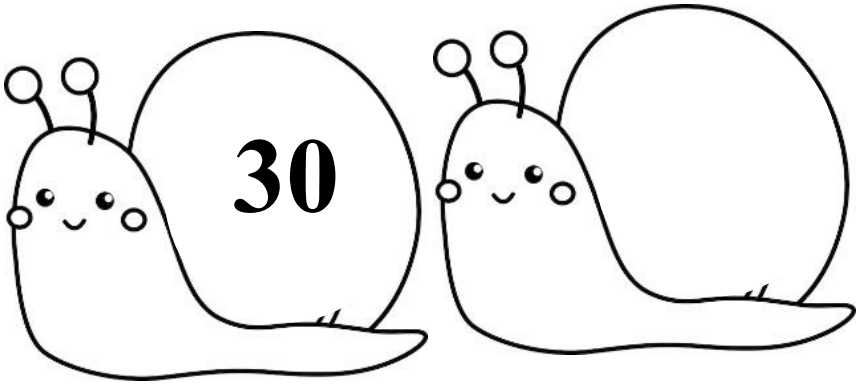

What comes after.

Q3. What comes before.

☐ 10	☐ 31
☐ 37	☐ 22

Q4.

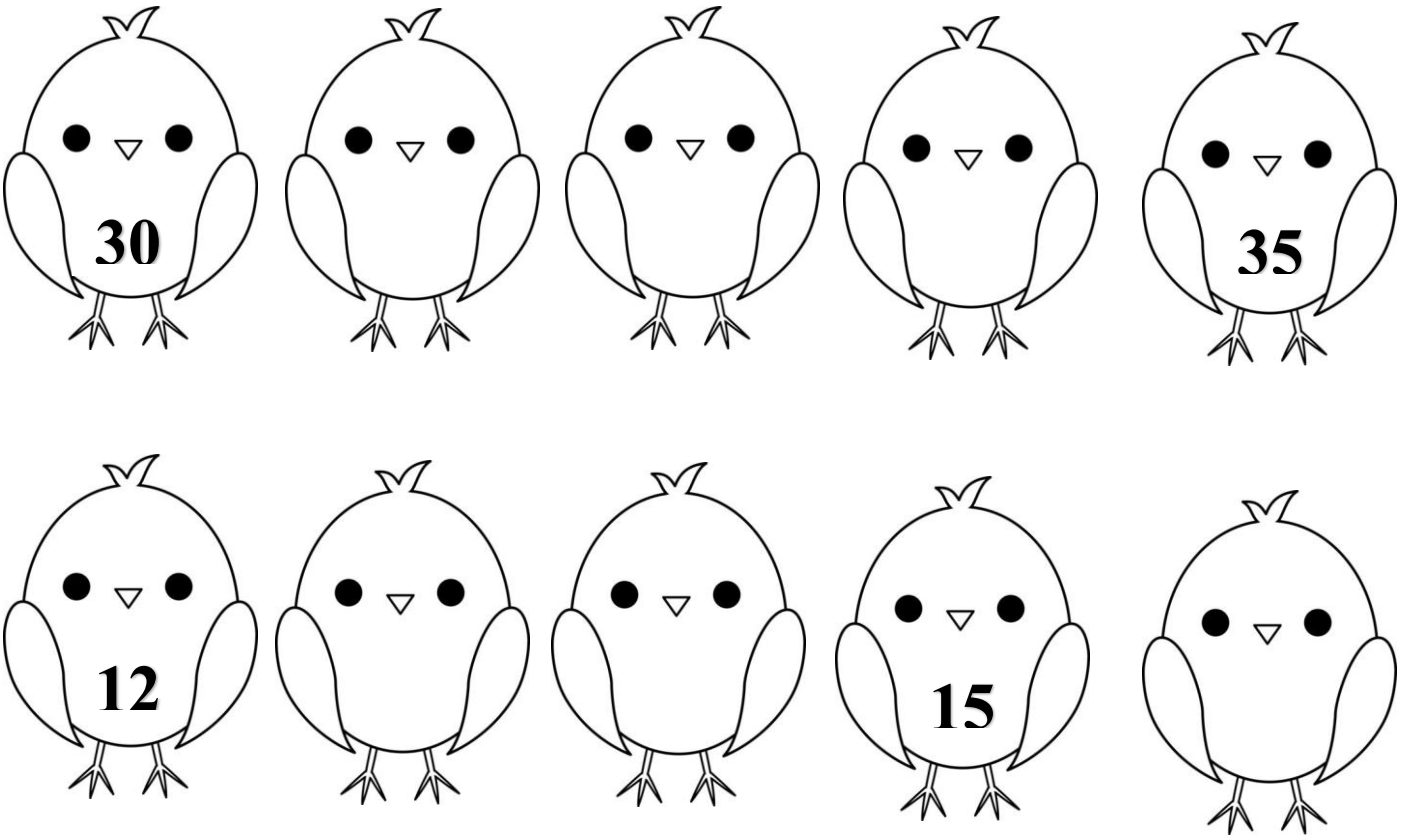

Write the missing numbers.