Brain International School
Recognised Senior Secondary School, Affiliated to CBSE
Vikas Puri, New Delhi

MATHS REVISION SHEET

TERM - I

GRADE - NURSERY

NAME -_____ **DATE - __/08/25**

Q1.

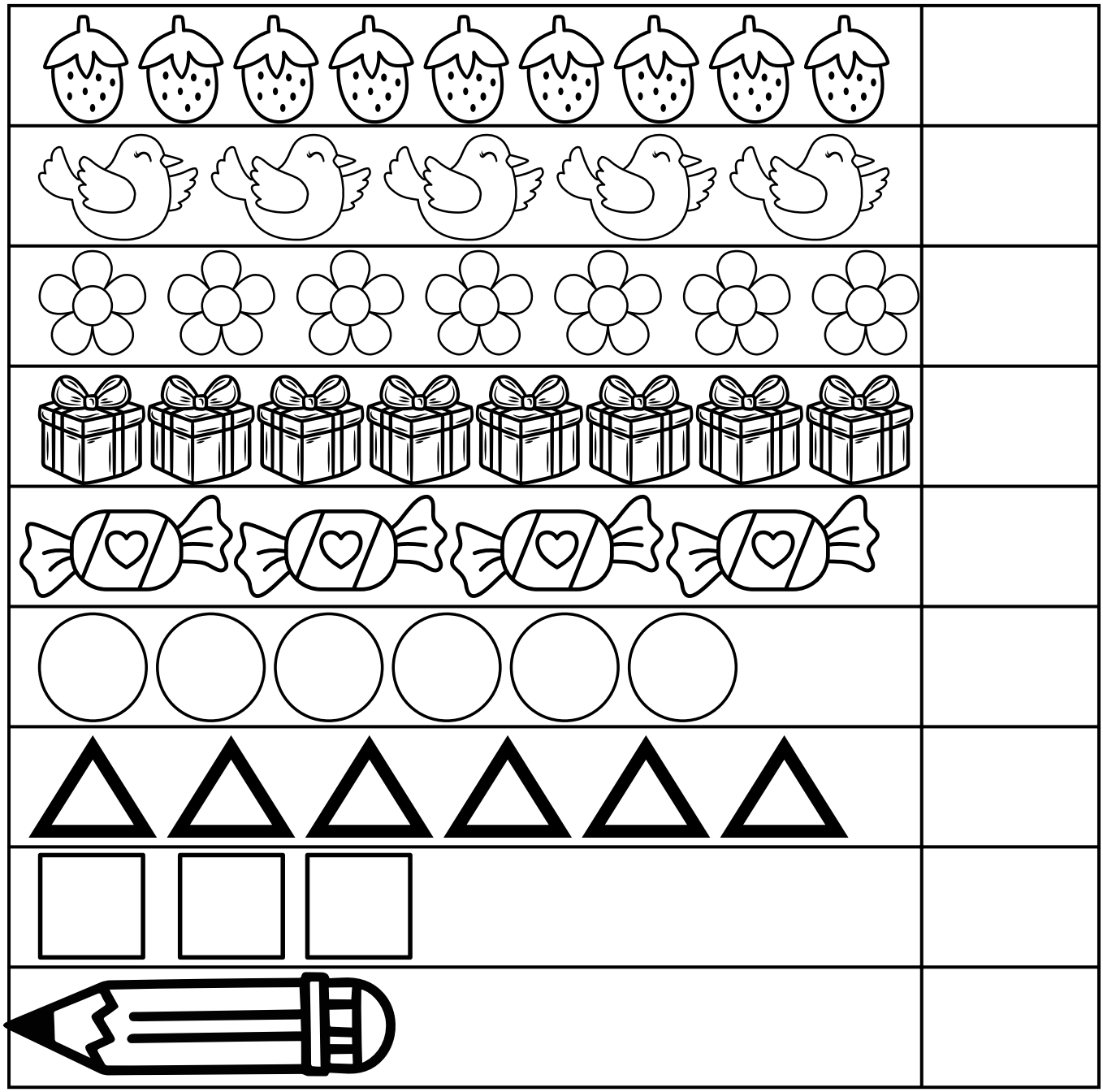

Count and write.

Q2.

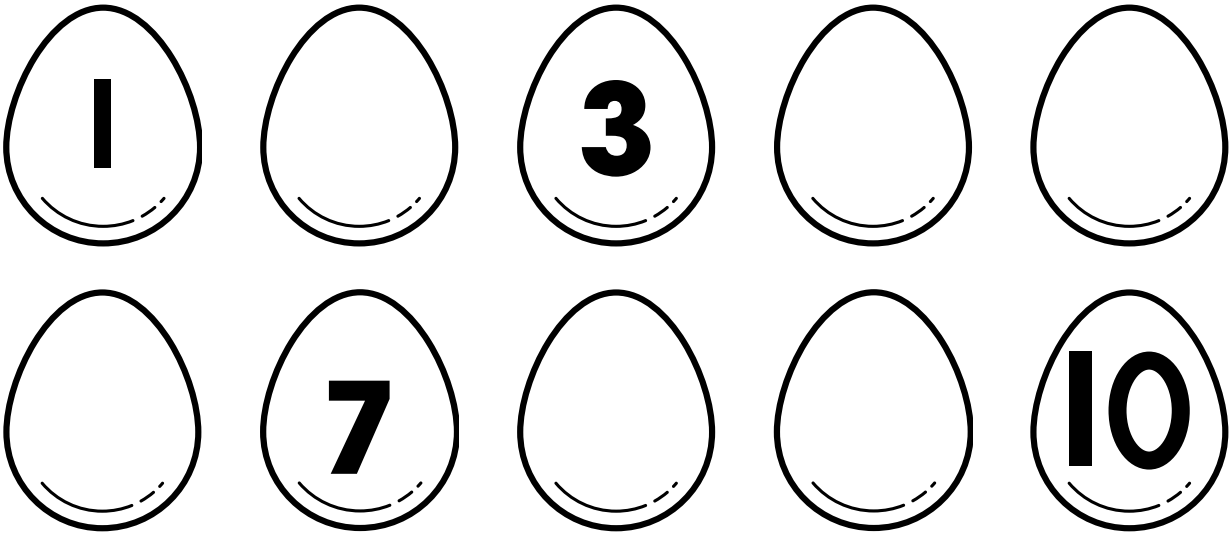

Write the missing number.

Q3. Write sequential counting 1 - 10.

T	O