Brain International School

Recognised Senior Secondary School, Affiliated to CBSE
Vikas Puri, New Delhi

NAME: _____ CLASS: I- _____ DATE: _____

Q1.

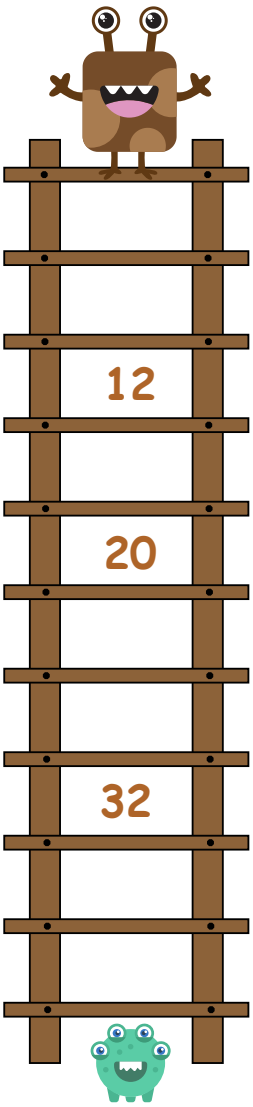

Skip the numbers by 4.

Count by 4's

Q2. Write the following numbers as words.

55	
70	
69	
53	

Q3.

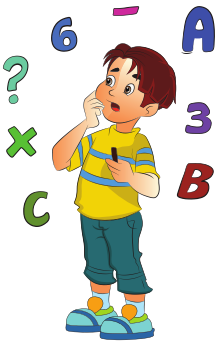

Fill in the missing numbers.

410		412		
415				

491	492			

Q4. Fill in the missing numbers to find the answer.

3 + ☐ = 10

7 - ☐ = 5

11 - ☐ = 6

Q4.

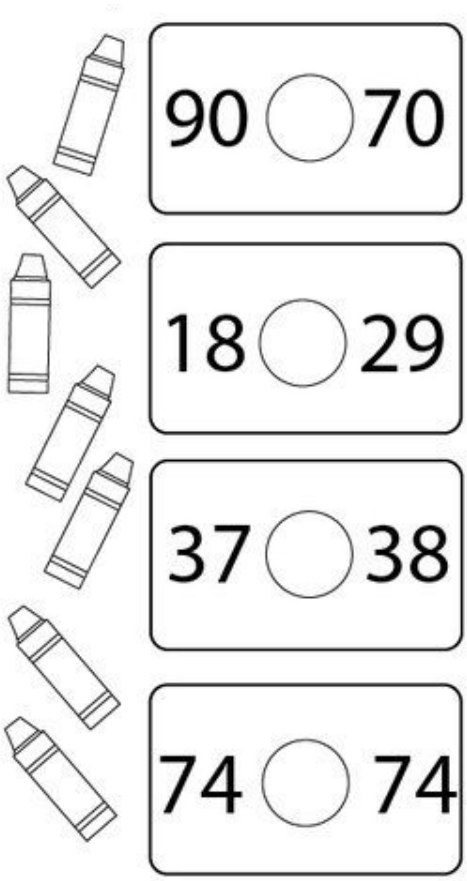

Put < , > or =

Q5.

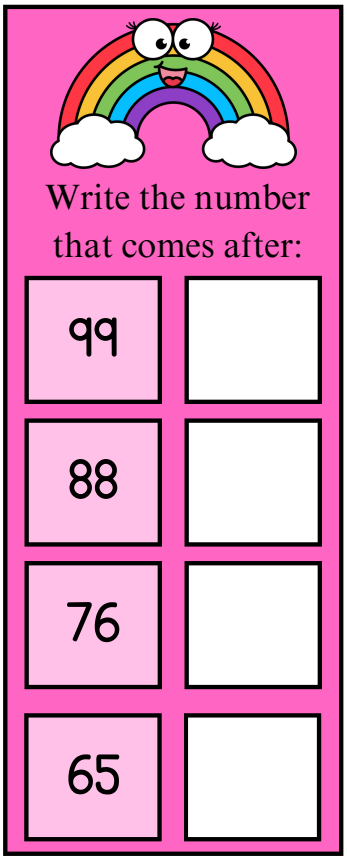

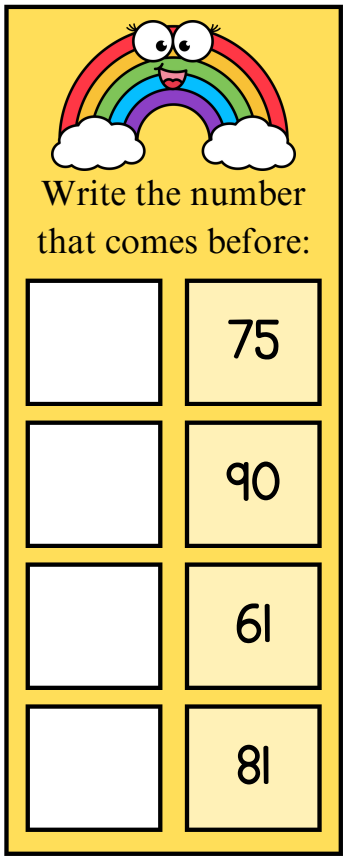

What comes after and before.

Q6. Arrange the numbers in ascending order.

99, 100, 89, 68, 55

_____

87, 62, 55, 75, 93

_____

Q7. Arrange the numbers in descending order.

74, 84, 55, 69, 45

_____

59, 86, 75, 99, 67

_____

Brain International School
Maths Worksheet- September

NAME: _____ CLASS: I- _____ DATE: _____

Q1.

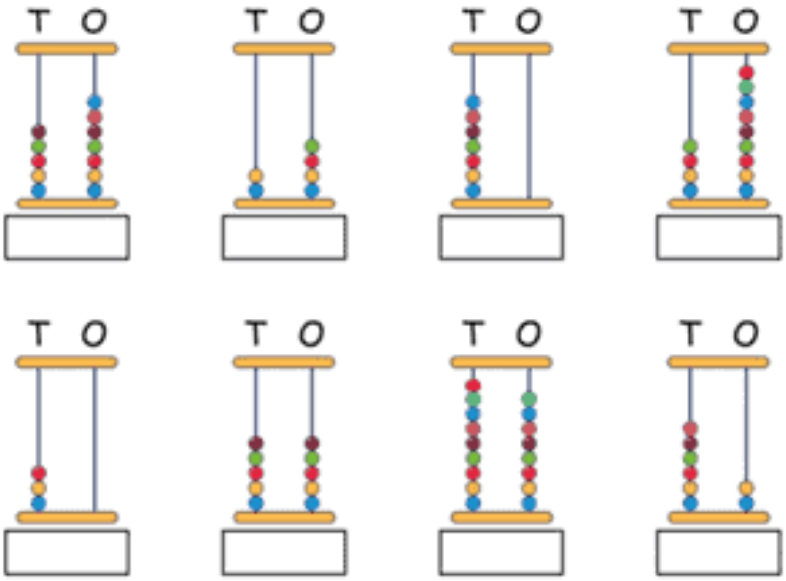

Count the beads and write the place value.

Q2. Match the ordinal number with its words.

4th •	• fifth
8th •	• third
2nd •	• eighth
6th •	• seventh
5th •	• fourth
7th •	• second
3rd •	• first
10th •	• ninth
9th •	• sixth
1st •	• tenth

Q3. Add:

16	44	21	34	36
+13	+31	+15	+22	+53

Q4. Subtract:

72	85	74	63	98
- 40	- 44	- 21	- 42	- 35

Q5. Count backwards and write the answer.

a.	83	82					77	76
b.	23	22					17	16
c.					95	94	93	92
d.		42	41	40			37	